Name _____ Date _____

Carbon Cycle

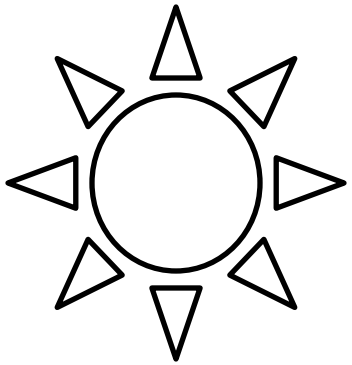

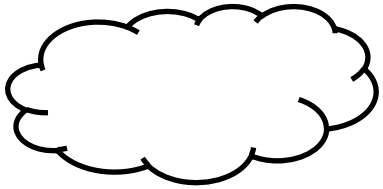

CO_2 in the Atmosphere

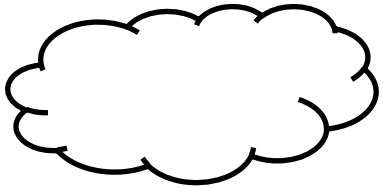

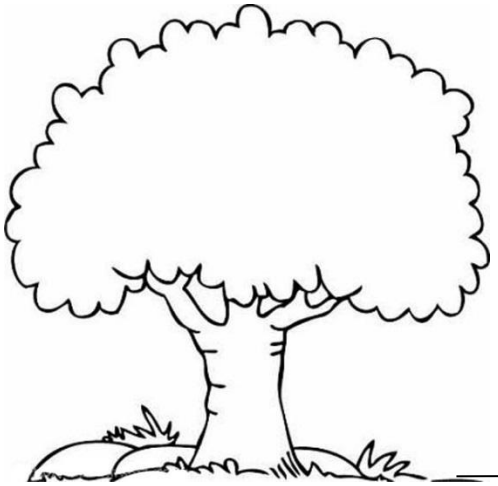

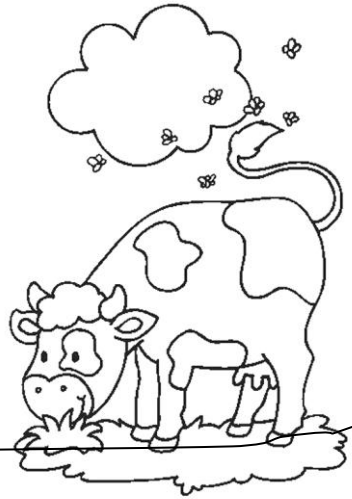

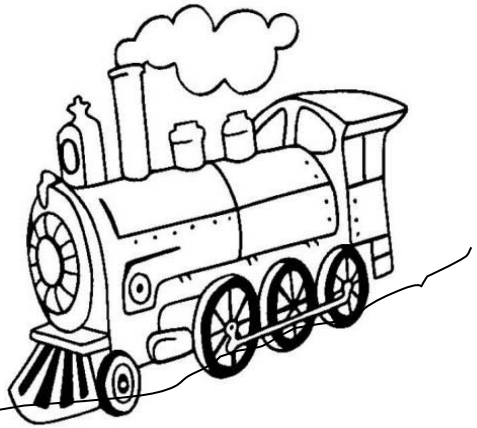

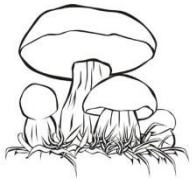

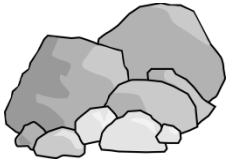

Coal

Name the process and draw arrows to indicate the direction of carbon movement