Review Quiz for Latitude and Longitude

Name: _____ **Date:** _____

1. Which of the following is NOT true of lines of longitude?

   A. They are semicircles

   B. They measure distances east and west of the prime meridian

   C. They run from pole to pole

   D. They are parallel lines

2.

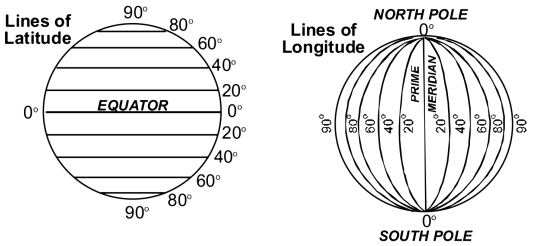

Use the diagram to answer the next question.

   What is the line of longitude that is west of the prime meridian, halfway between 0° and 180°?

   A. 90° E longitude B. 45° E longitude

   C. 90° W longitude D. 45° W longitude

3. Which of the following animals would you most likely find at 80°N and 20^0 West?

   A. Toucan bird B. Lion

   C. Polar Bear D. Penguin

4.

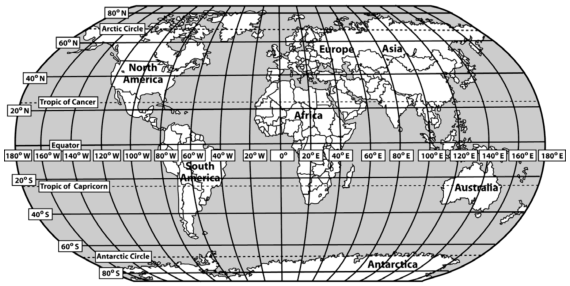

Use the map to answer the next question.

The World

   30° S, 60° W is the location for

   A. South America. B. North America.

   C. Australia. D. Asia.

5.

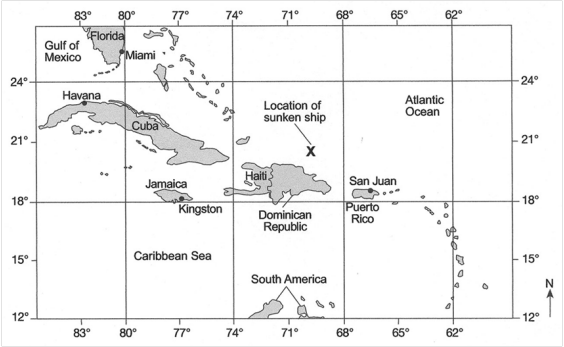

   Based on the map, what are the coordinates for the sunken ship?

   A. 70° N and 20° S B. 20° N and 70° E

   C. 20° N and 70° W D. 20° S and 70° W

6. How are latitude and longitude lines drawn on a globe of Earth?

A. Latitude lines are parallel to the equator and longitude lines meet at the poles.

B. Latitude lines are parallel to the prime meridian longitude lines meet at the equator.

C. Longitude lines are parallel to the equator and latitude lines meet at the poles.

D. Longitude lines are parallel to the prime meridian and latitude lines meet at the equator.

7. What is the 0° reference point for lines of latitude?

A. the International Date Line

B. the 180^0 meridian

C. the equator

D. the prime meridian

8.

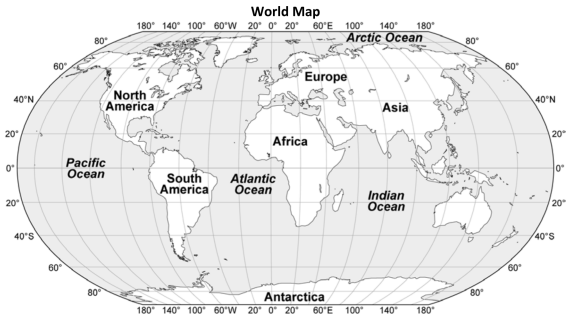

Use the map below to answer the following question.

In which hemispheres is **most** of South America located in?

A. Northern hemisphere and eastern hemisphere

B. Northern hemisphere and western hemisphere

C. Southern hemisphere and eastern hemisphere

D. Southern hemisphere and western hemisphere

9. What is the 0° reference point for lines of longitude?

A. the equator

B. the prime meridian

C. the International Date Line

D. the 360th meridian

10.

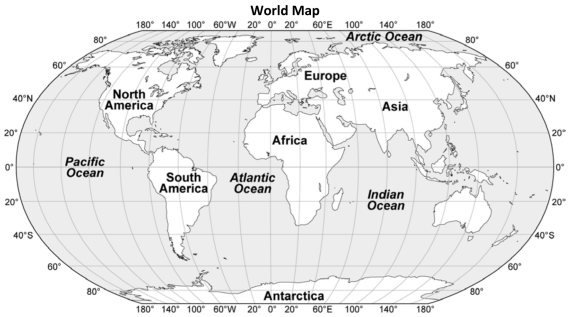

Use the map below to answer the following question.

A ship is at 20° south latitude and 80° east longitude. Which *best* describes the location of the ship?

A. in the middle of the Indian Ocean

B. off the west coast of Africa

C. off the west coast of South America

D. in the middle of the Arctic Ocean